Соревнования ракет

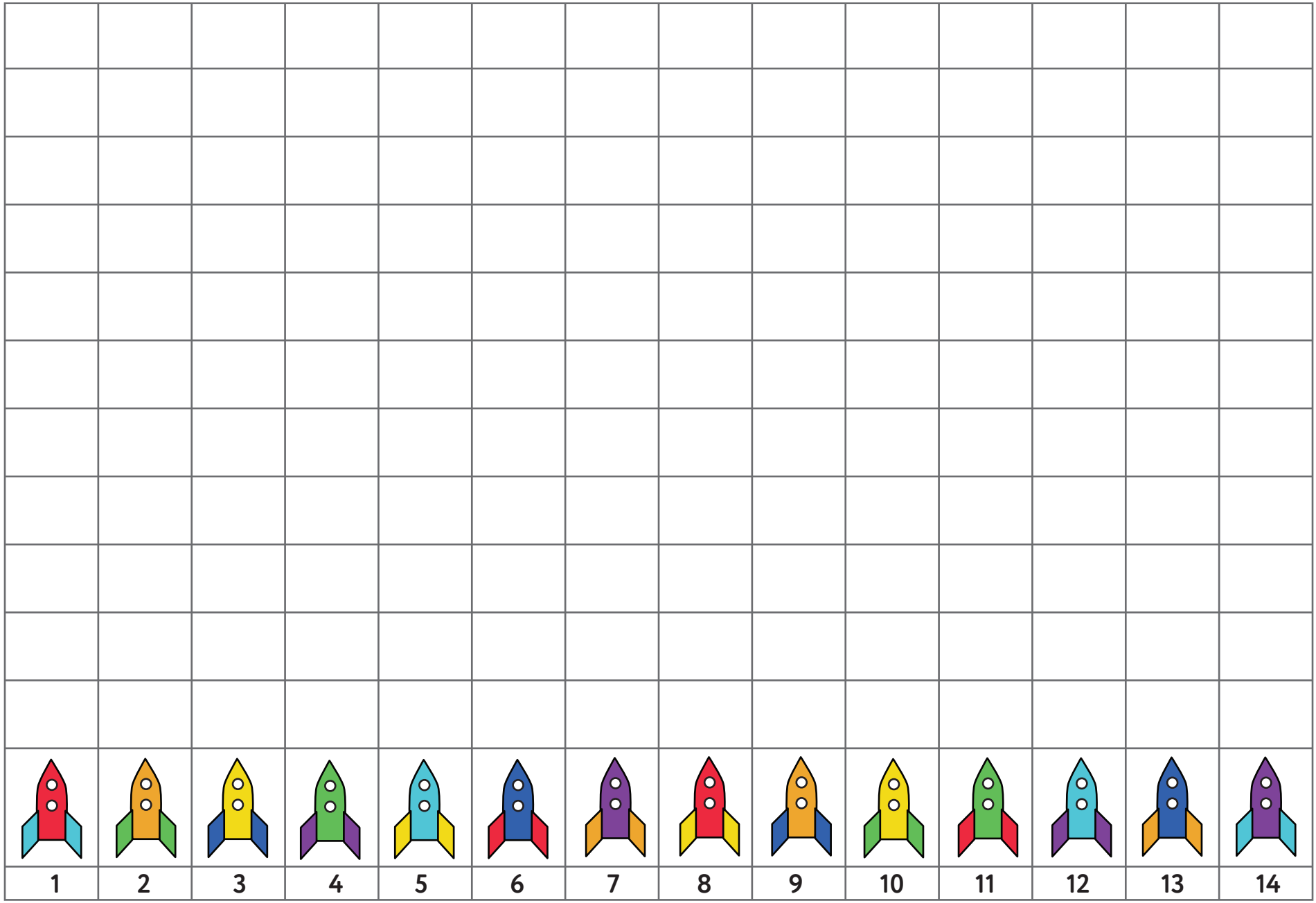

Брось 2 кубика, посчитай сумму выпавших точек и запиши в столбик с таким же числом.